académie Corse

MINISTÈRE DE L'ÉDUCATION NATIONALE

MINISTÈRE DE L'ENSEIGNEMENT SUPÉRIEUR ET DE LA RECHERCHE

L'ENIGME du JOUR

ENIGME N°5 - niveau GS

Nombre de pattes

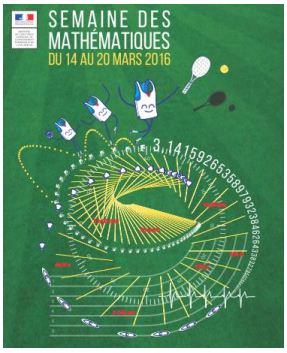

Combien y a-t-il de pattes en tout sous le bandeau ?

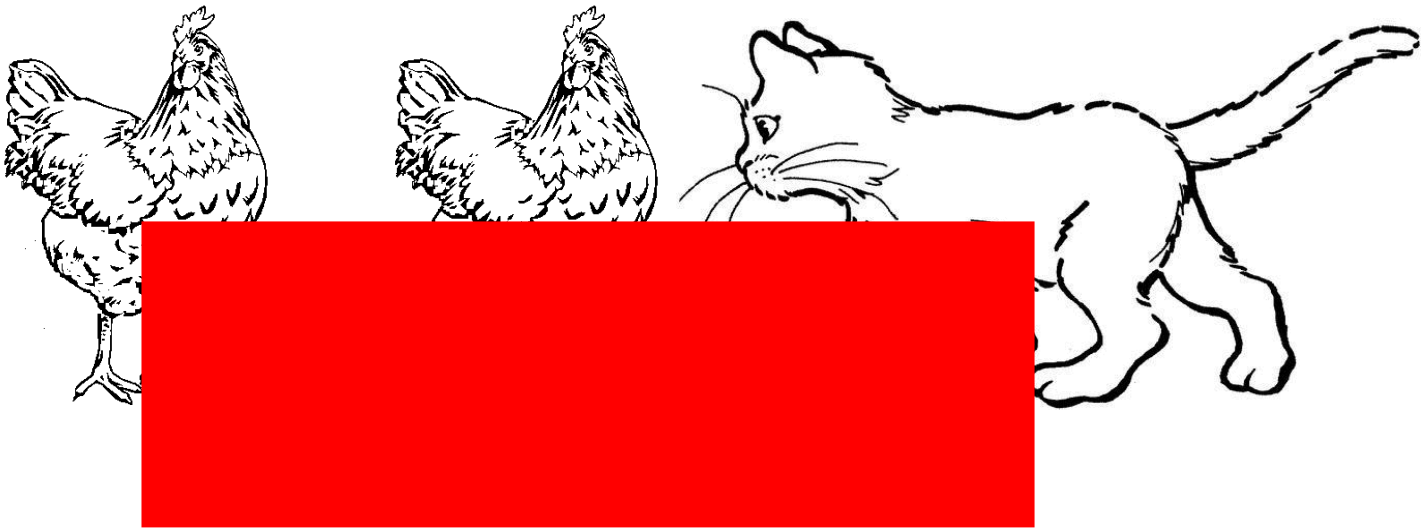

MINISTÈRE DE L'ÉDUCATION NATIONALE

MINISTÈRE DE L'ENSEIGNEMENT SUPÉRIEUR ET DE LA RECHERCHE

L'ENIGME du JOUR

CORRIGE ENIGME N°5 - niveau GS

Nombre de pattes

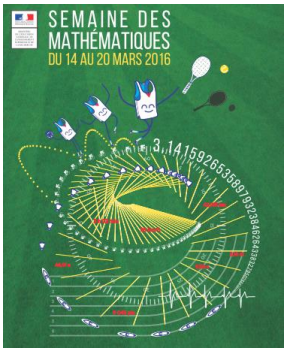

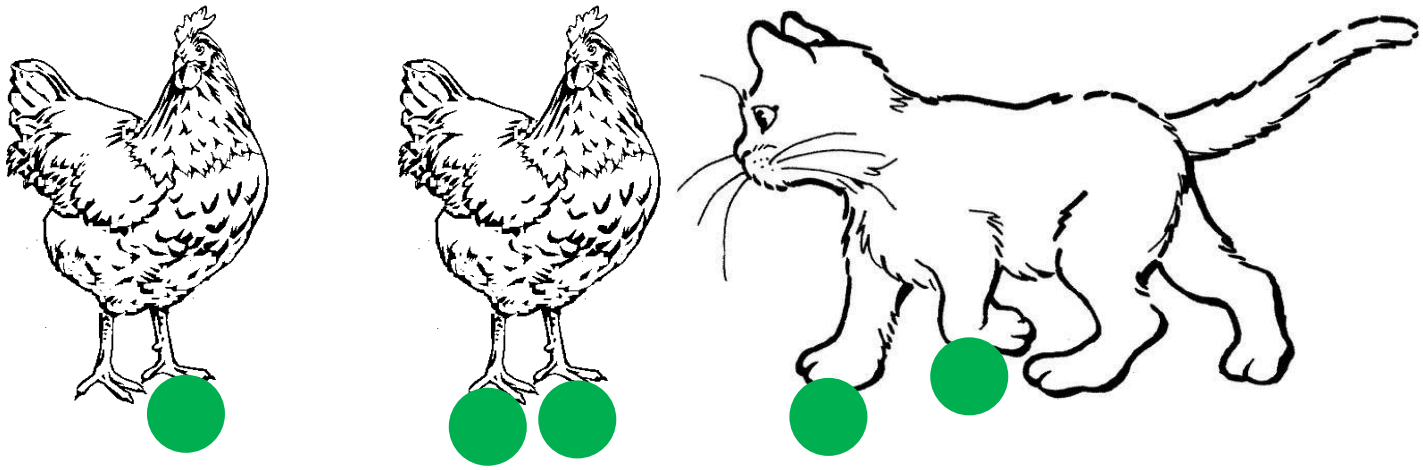

5